Kendriya Vidyalaya 2, Itanagar

Class-5 ***Holiday Homework.***

English

Q1. Daily write 5 words with their meaning and use them into sentence.

Q2. 1 page handwriting on daily basis.

Q3. Learn poem "Class Discussion" and "Nobody's friend".

Q4. Find the opposite of these words:

a) Happy
b) Smile
c) Active
d) Afraid
e) Bitter
f) Borrow

Q5. You woke up one morning and found yourself in the land of dwarfs. Write a paragraph describing your experiences there and how you got back home finally.

Q6. Write the summary of the story : The little bully.

Q7. Defination of Verb with example.

Q8. Underline the verb in following sentences

a) The students are walking beside the road.
b) Sita sings melodiously.
c) Riya dances very well.
d) Raman cooks delicious food.
e) Ram and Shyam studies together.

कक्षा- पांचवीं, विषय- हिन्दी

1. **पठन-** एक दिन की बादशाहत से स्वामी की दादी, इस पाठ तक शुद्ध उच्चारण में पाठवाचन करो।

2. **लेखन-**

i) गुरु और चेला एवं बाघ आया उस रात इन कविताओं को सुन्दर अक्षरों में लिखिए।
ii) अपने विद्यालय के बारे में दस वाक्य लिखिए।

3. **सृजनात्मक लेखन**- दिए गए विषयों पर पांच -पांच वाक्य लिखिए।

i) मेरी दादी/ नानी

ii)पानी का महत्व

4. **वर्तनी**- कक्षा पांचवीं की किताब रिमझिम 5 इस किताब से 25 शब्द छांटकर लिखिए।

5. जलचक्र (water cycle) क्या होता है? पांच वाक्यों में लिखिए। जलचक्र का सुन्दर चित्र बनाकर उसमें रंग भरो।

Subject EVS

Answers The Following Question

Q.1) Observe and describes the shape of the Earth?

Q.2) On a Globe, Identify continents and Oceans, Countries ? Explain In Brief?

Q.3) Identify and paste the famous historical monuments of India?

Q.4) Collect information about the famous Institutes of Mountaineering in India? And their location? [Activity]

Winter holiday homework- Maths

I) **Practice the following problems.**

A) 406/100 =……

B) 2/100 = …….

C) Convert the following decimals fractions into simple **fractions**

3.2 = …….. 5.60 = ……..

D) Find the sum: 43.26 + 29.65 = ……

E) Find the difference: 92.3 6 - 27.87 = …….

F) Find the product: 28.05 X 10 = …….

G) The place value of 8 in 63. 82 = …….

H) 0.25 m =…….cm.

I) 6 + 7 + 3100 = …….

J) 4 + 3.5 = ……

II) **Solve the following problems.**

1) The distance between town A and Town B is 5cm on the map. Find the actual distance on the ground if the scale of the map shows- 1cm= 50km on the ground.

2) Find the area of a rectangular garden of length 30 m and width 20 m. Also, find the length of rope required to fence the garden.

3) The temperature of Itanagar town on Tuesday was recorded as 22.50 C and it increased by
1.60C on Wednesday. Find the temperature on Wednesday?

4) Rahul brought a book for Rs 85.50 and a pen for Rs35.25.how much money did he spend altogether?

5) A pen costs Rs. 8.50 . Keerthana buys two pens and gives 20 rupees to the shopkeeper. How much money will she get back?

6) A square ground has a perimeter of 360 metres. How much is its area ?

7)

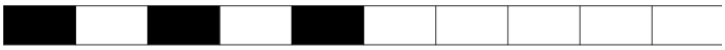

Represent the shaded part as FRACTION and DECIMAL.

Decimal = ……. Fraction = ……..

8) Draw and find the AREA and PERIMETER of the RECTANGLE whose length is 5cm and breadth is 2cm.

9) Find the LCM and HCF of 36 and 48.

10) Draw different nets of a cube. (Minimum 5)

III) **Solve the following.**

Items	Price per item (rupees)
Chocolates	15.25
Balloons	6.50
Chips packets	30
Paper cups	4.75

11) Look at the price list of various items given below and answer the following questions.

A) Find the cost of 3 CHOCOLATES?

B) Roshan bought 2 BALLOONS and a CHIPS PACKET, How much money should he pay in all?

C) Neha bought 4 paper cups and gave rupees 20 to the shopkeeper, how much money would she get back?

12)

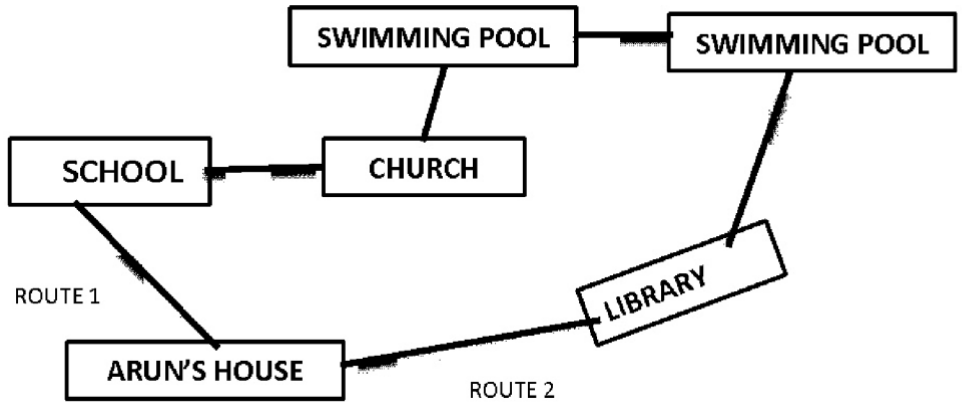

Look at the given map and answer the questions given below.

1. _____ is the shortest path for Arun to reach CHURCH.(Route 1 , Rout
2. _____ is between Church and Arun's house.(Library , School)
3. Swimming pool is towards the _____ of LIBRARY.(Left , Right)
4. Park is towards the _____direction of the Church.(North , West)

13)

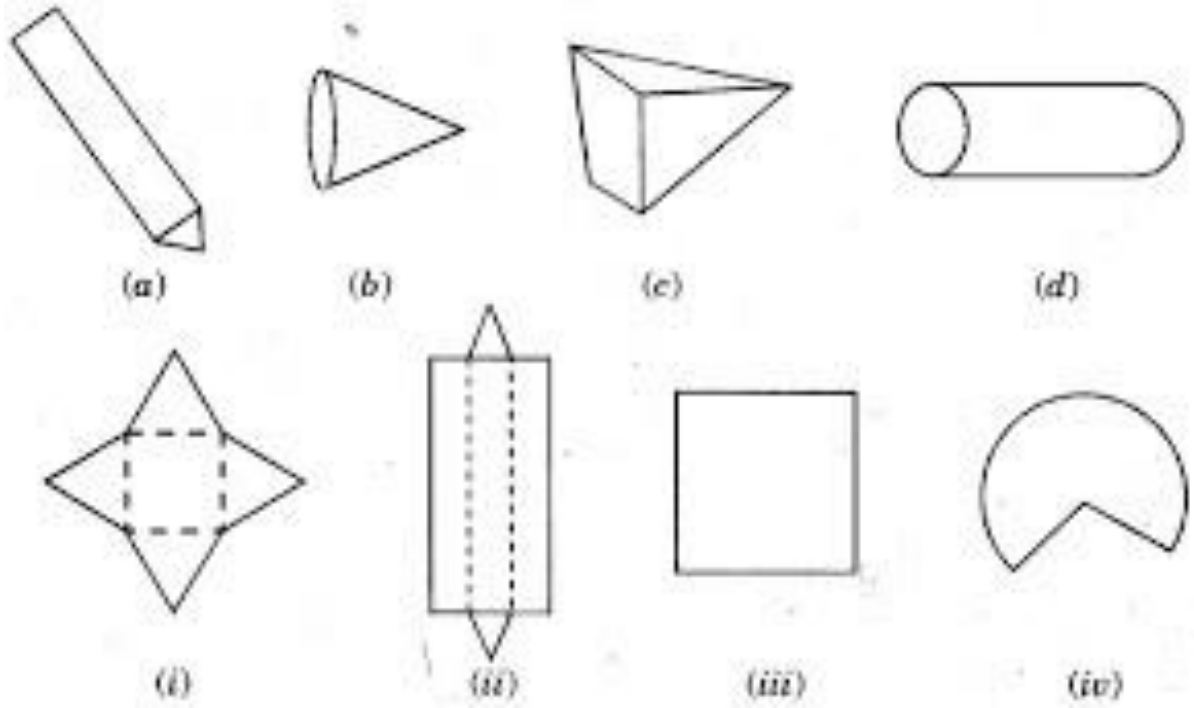

Match the following shapes with their nets.

14) Write the **Multiplication tables** from 2 to 20.

15) **Activity**: Prepare a decimal place value chart by using a Cardboard sheet.

KENDRIYA VIDYALAYA NO.2 ITANAGAR

HOLIDAY HOMEWORK FOR WINTER BREAK(2023-24)

CLASS- IV

English

1. Write FIVE pages of handwriting.
2. Write and learn the spellings of new words from lesson
3. Write five sentences about Your family, The tree
4. Make two questions of each using question words-
   Why, what, who, where, when
5. Learn question answer of Term-2 syllabus.
6. Write 10 adjectives and make sentences using those words.

विषय - हिन्दी

१. अपनी हिंदी की पाठयपुस्तक में से दो पाठ सुलेख लिखिए

२. अपनी हिंदी की पाठयपुस्तक की एक कविता याद करें ।

३.महात्मा गाँधी के बारे में एक अनुच्छेद लिखिए । (१० लाइन)

४. निम्नलिखित अध्यायों के प्रश्न उत्तर याद करिये -

स्वतंत्रता की ओर

थप्प रोटी दाल

५. बीज जिनसे तेल निकलता है , सम्बन्धी चार्ट बनाओ ।

६. रोज पाठयपुस्तक का एक पेज पढ़ना ।

EVS

1. Good food is essential for health it helps us to grow,give us energy to protect us from disease.

Make a chart on different nutrients like carbohydrates,vitamins,protein,calcium,fat etc.

2. Plant a tree in your home on the occasion of new year and take care of your plant.

3. Make a list of spices which are used in your home and write their uses.

4. Help your mother in cooking and serving food at home.

5. Write names of 5 harvesting festivals and names of states in where they are celebrated.

NOTE : KEEP REVISING PREVIOUS CHAPTERS.

MATHS

1. Colour½ of shapes

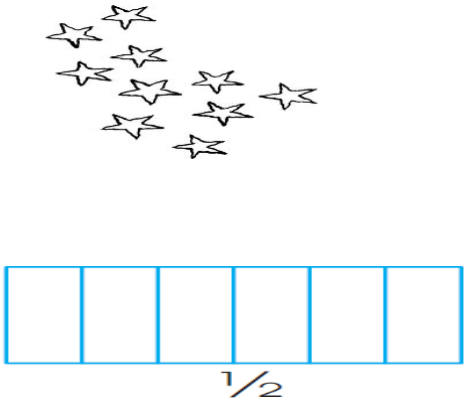

Colour ¼ of these shapes

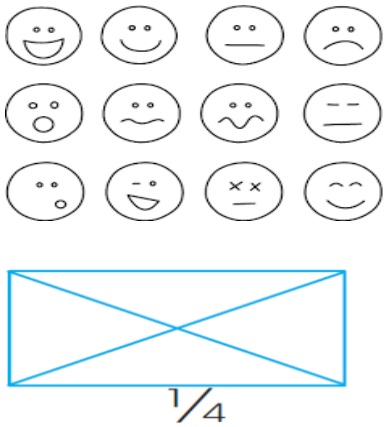

2. **Solve the given multiplications.**

a) 65 X 6 b) 53 X 7

c) 126 X 4 d) 4673 X 3

e) One crab has 8 legs, So 32 crabs have how many legs?

3. **Solve the given divisions.**

a) 144 divide by 2 b) 625 divide by 5

c) Ram bought 124 balloons and distributed to his 3 children equally. Each child got how many ball

4. **Continue the following patterns**.

a. 26Z,25Y,24X,……,……,……,……

b. 123,234,345,……,……,……,……..

c. ABC,DEF, GHI,……,……,……,……

5. **Draw a circle with radius 2 cm. Using the same centre draw 2 more circles, with radius 3 cm and 4 cm respectively.**

6. **Answer the following questions based on the price list given below.**

Items	**Price in Rs(per kg)**
Tomato	16
Potato	24
Onion	10
Carrots	20

a) Find the cost of ½ (half) kg of tomatoes._____

b) What is the price of 3/4 kg of potatoes?_____

c) Which costs more - ½ (half) kg of onion or ½ (half) kg of carrots?

_____

d) What is the total cost of 1 kg onions and ¼ kg carrots? _____

7.

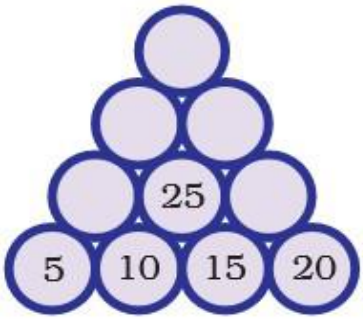

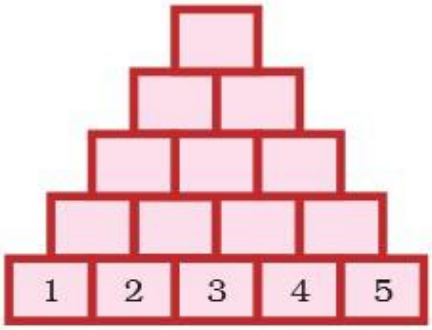

Numbers can be arranged as a tower. Start from below and complete following number towers.

Rule: Add 2 numbers below to get the number in the box above.

8)

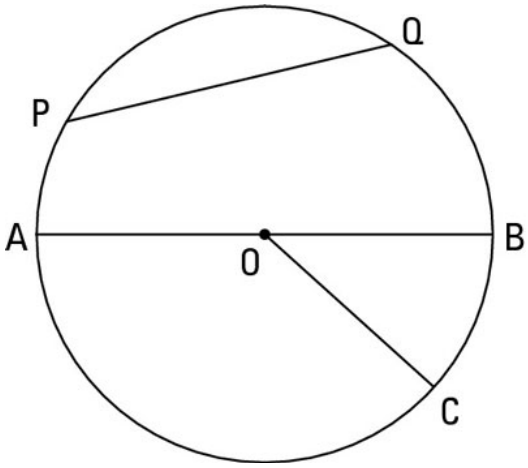

Identify the following parts of the circle .

CENTRE = _____

RADIUS = _____

DIAMETER = _____

CHORD = _____

9)

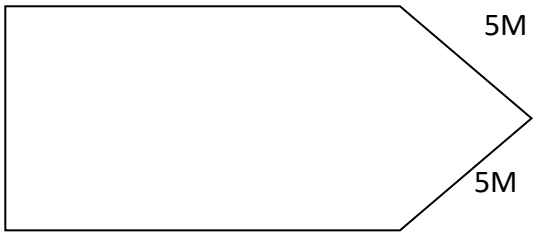

Find the **boundary** of this field? 10M

10). **A hockey field is 71m long and 65m wide. How long is the boundary of the field? If Rahul took 2 rounds of it, how much distance he covered?**

Ans:

11)

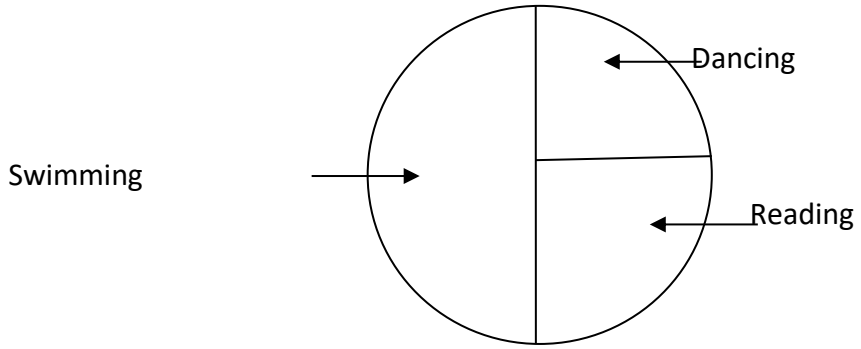

Observe the chapatti chart of different activities liked by children and answer the following questions. **1x4 =4**

i) How many children like swimming?

a) Half b) one -fourth c) three - fourth

ii) How many children like reading?

a) Half b) one -fourth c) three – fourth

If there are 80 children then

iii) How many children like swimming? _____

iv) How many children like dancing? _____

12) **Write and learn the multiplication tables from 2 to 10.**

KENDRIYA VIDYALAYA NO.2 ITANAGAR

HOLIDAY HOMEWORK FOR WINTER BREAK (2023-24)

CLASS – III

ENGLISH

1. Write any 10 nouns, 10 verbs, 10 adjectives and 10 adverbs from the lessons taught in Term-2.
2. Write a short story on your own based on animals or birds.
3. Write the names of any 10 animals with the names of their houses and young ones.
4. Write five sentences about your school.
5. How did you spend your Winter Break, write in 10 sentences.

HINDI

01. रोज एक पेज सुलेख ?

02. कोई 1 कविता याद करनी है?

03. विलोम शब्दों का फलैश कार्ड बनाएँ।

04. 10 पयाडयिाची शब्दों का फ्लैश कार्ड बनाओ।

05. चार्ड पेपर पर विभिन्न प्रकार की भमचड की फोर्ो चचपकाएँ।

EVS

Q1 Make a bird bath .Keep the bird bath outside of the house .
Q2 write the names of animals -

You have touched	You have not touched but you can touch	You can not touch		

Q3. How could you SAVE THE WATER ? Write any four methods .

Q4. Do you have these names in your list? Find out what these animals eat?

Rat Cockroach Pig Bat Crow Squirrel Monkey Spider Lizard

MATHS

1 Learn and write number names from 1 to 500. (five hundred)
2 Learn multiplication table from 1 to 12
3 Write Multiplication tables from 1 to 20 (5 times.)
4 Practice two digit additions with carry over.
5 Practice two digit multiplication.

KENDRIYA VIDYALAY NO.2 ITANAGAR

Winter Holiday Homework

English

1.Learn the poem, This is my town.

2.practice writing daily 1 page in your English copy .

3.Write 5to 10 line about how you spend your winter break or If you have gone somewhere, write about it.

4.Learn the spellings of new words in unit -1

5. Write 10 names of noun .

6. Write and learn the spellings of days of the week and months in a year.

हिन्दी

प्रश्नः अपने घर के बड़े सदस्यों के पसंदीदा वस्तुओं की सूची बनाओ।

जैसे दादा जी को क्या पसंद, पापा को क्या पसंद, मम्मी को क्या पसंद, इत्यादि।

प्रश्न: दस विशेषण शब्दों को लिखो और उनसे दस वाक्य बनाओ।

प्रश्न: पांच मुहावरे जो घर पे उपयोग होता है उनको वाक्य में प्रयोग कर पांच वाक्य बनाओ।

प्रश्न: अपने विद्यालय के बारे में पांच प्रमुख वाक्य लिखो।

EVS

Question: Use a A4 Size paper and make a list of those people who help you in your daily life with their work.

Question: Write 5 sentence about the importance of Plants 🌲🌲 in our Life.

Question: Write 5 sentence about traffic Rules importance.

Maths

Q1 Learn and write table from 2 to 12 (3 times)

Q2. Addition

- 12 balloons+ 6 balloons=
- 15 caps + 7 caps =

Q3. Subtract

- 14 toffees – 8 toffees
- 18 toffees – 14 toffees

Q4. Draw these lines

- Slanting line
- Wavy line
- Curvy line
- Zig Zag line

Q5. On a A4 size paper draw a figure using different lines.

KENDRIYA VIDYALAYA No.2 ITANAGAR
HOLIDAY HOMEWORK - WINTER BREAK

CLASS – I

English

1- Write one page handwriting daily (new words)
2- Revise and learn 2 UNITS.
3-Write five lines on Yourself.
4-Write 10singulars plurals,10 opposites and 10action words(ing words)
5- Learn poems in the text book with action.

HINDI

1. A4 पेज़ पर बारह खड़ी लिखो।
2. कोई 5 प्रकार के अनाज के दाने A4 पेज़ पर चिपकाओ और उनके नाम लिखो।
3. A4 पेज़ पर पेड़ का चित्र बनाओ और उसपे 5 वाक्य लिखो।
4. पाठ 7 से 10 तक अभ्यास कार्य याद करो।
5. 1 से 20 तक हिन्दी में गिनती लिखो।

EVS

1. Write the name of any three means of transport and also paste the picture .
2. Prepare a Family tree with photos and write your relationship.
3. Paste the pictures of 10 Domestic and wild animals.
4. Paste the pictures of Different types of transportation.
5. Draw your favourite food. Write about it.

MATHEMATICS

1-DO 10 ADDITION AND 10 SUBTRACTION
2-LEARN THE MULTIPLICATION TABLE FROM 2 TO FIVE
3-Draw different shapes and write their names
4-Learn the number from 1 to 100
5- Revise and learn 6 chapters.